Concept: Length and Perimeter

Skill: I can measure, compare, add and subtract lengths (m/cm/mm).

SMALL STEP: Measure Length (R) - AMBER

1. Ben and Ciara are discussing the measurement of a plant seed.

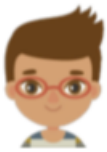

Ben: I think a plant seed would measure 6mm.

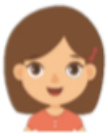

Ciara: I think a plant seed would measure 70mm.

Who do you agree with? Explain why.

Working out/Answer

2. Tia and Seth are discussing the measurement of a book.

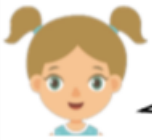

Tia: I think a book would measure 25cm.

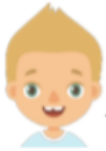

Seth: I think a book would measure 4cm.

Who do you agree with? Explain why.

Working out/Answer

3. Sid has measured the fish.

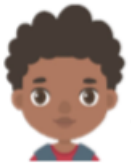

I think the fish is 20cm long.

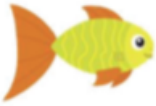

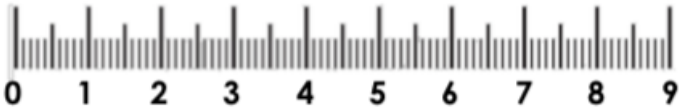

Not drawn to scale

Is he correct? Convince me.

Working out/Answer

4. Jen has measured the paper clip.

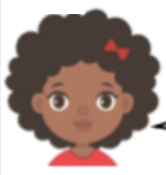

I think the paper clip is 30cm long.

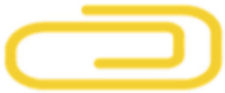

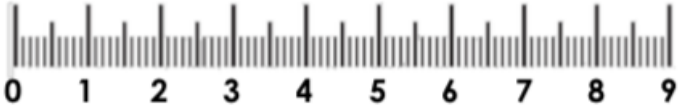

Not drawn to scale

Is she correct? Convince me.