Counting forwards & backwards

Cut out and place the tiles in the correct position in the table.

Each row must contain a number, word and a picture.

What comes before?	Amount	What comes after?
	three	
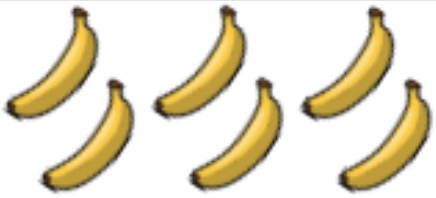		
		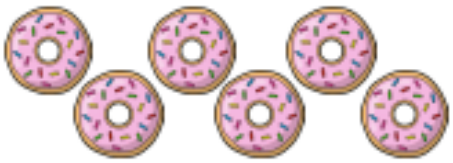
	8	
3		
		seven
	one	
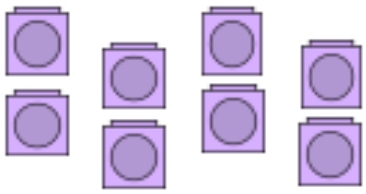		

eight	2
0	ten
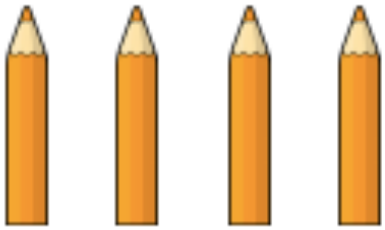	four
6	nine
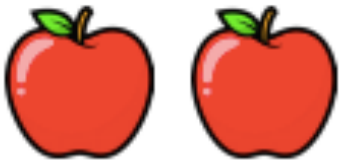	7
five	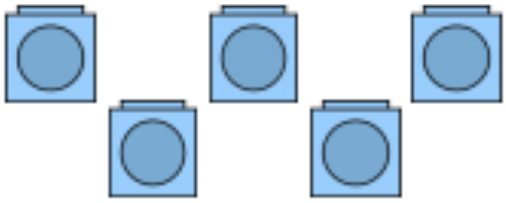
9	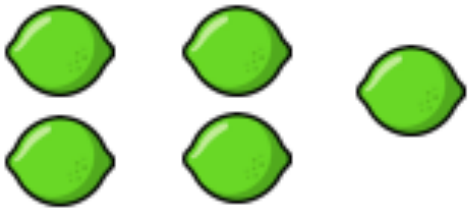
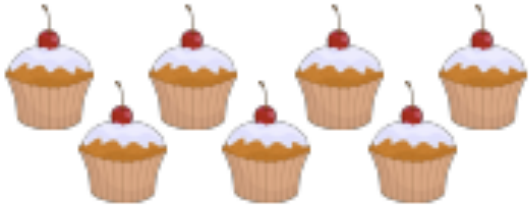	4

Answers – Counting forwards & backwards

Example of correctly completed table:

What comes before?	Amount	What comes after?
2	three	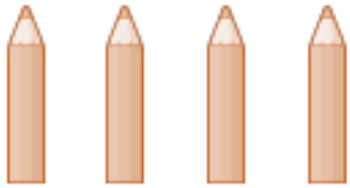
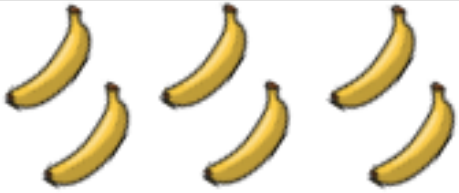	7	eight
4	five	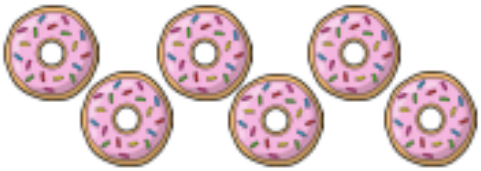
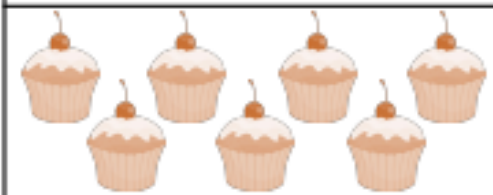	8	nine
3	four	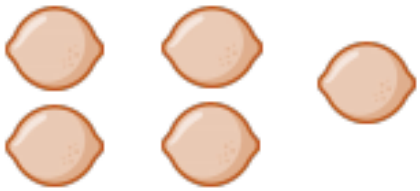
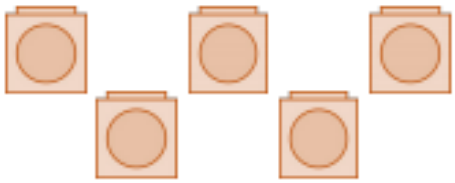	6	seven
0	one	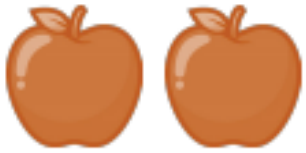
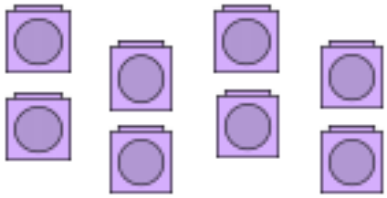	9	ten