Maths Challenge Cards

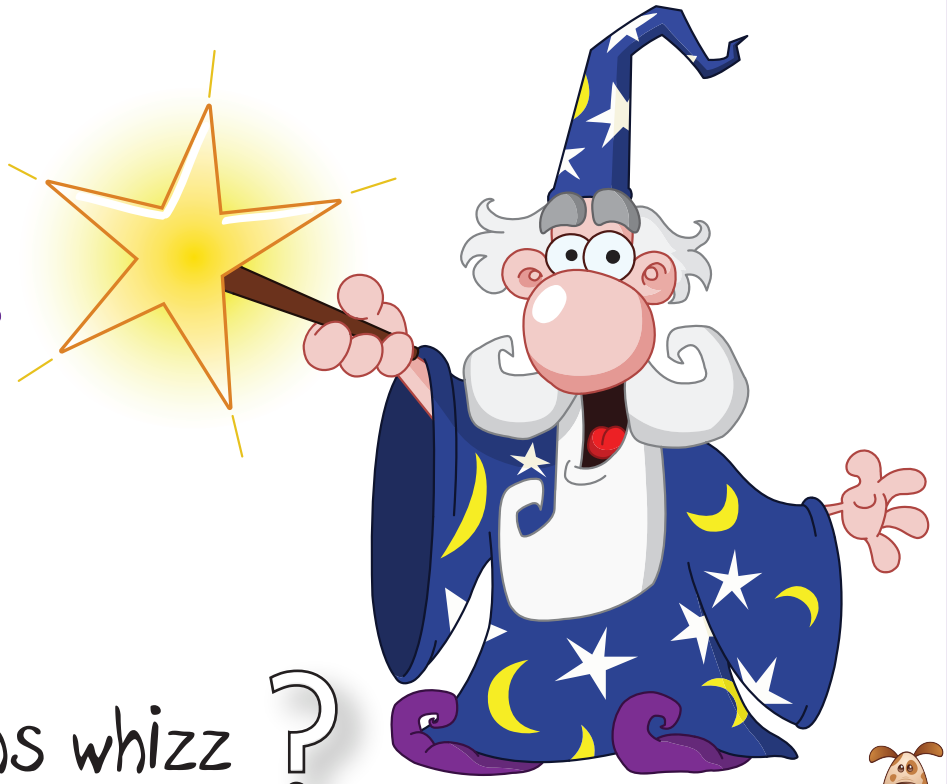

Are you a maths whizz ?

Copyright 2011 www.tpet.co.uk

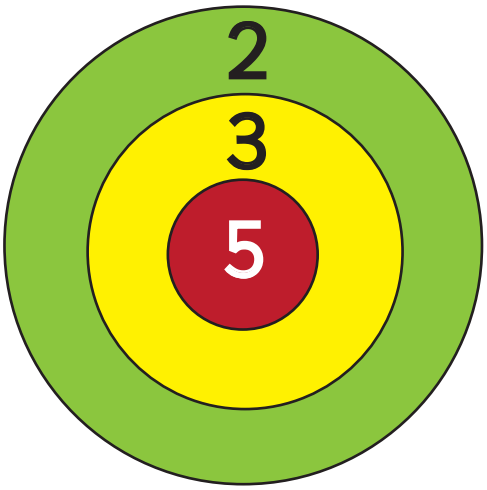

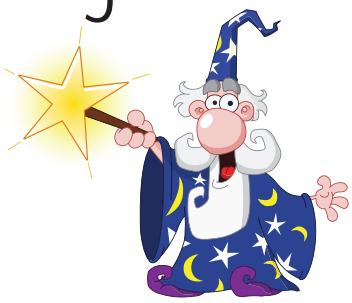

★ Here is a dart board.
You have 3 darts to throw.
What is the lowest and highest total you could get with all 3 darts.

★ How many different totals could you score with 3 darts?
Record your answers.

Maths Challenge Cards

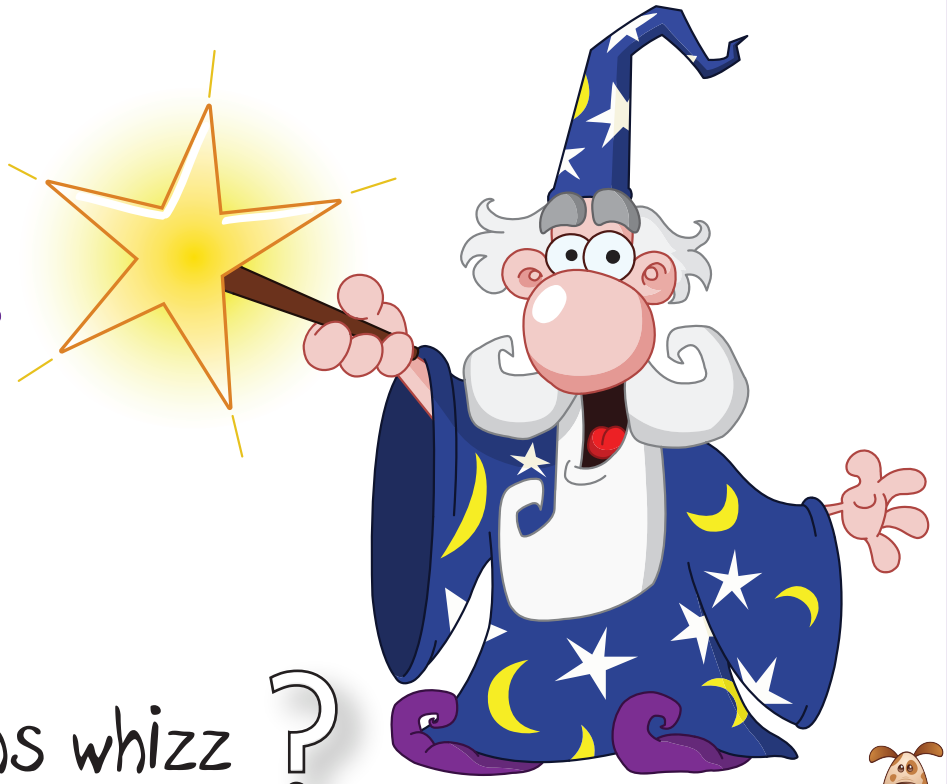

Are you a maths whizz ?

Copyright 2011 www.tpet.co.uk

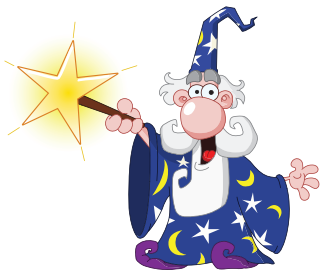

I'm thinking of a number.
If I halve it I get 6.

- What number was I thinking of?
- How do you know? What calculation did you do?
- Can you think of a number and halve it?

Year 2

Maths Challenge Cards

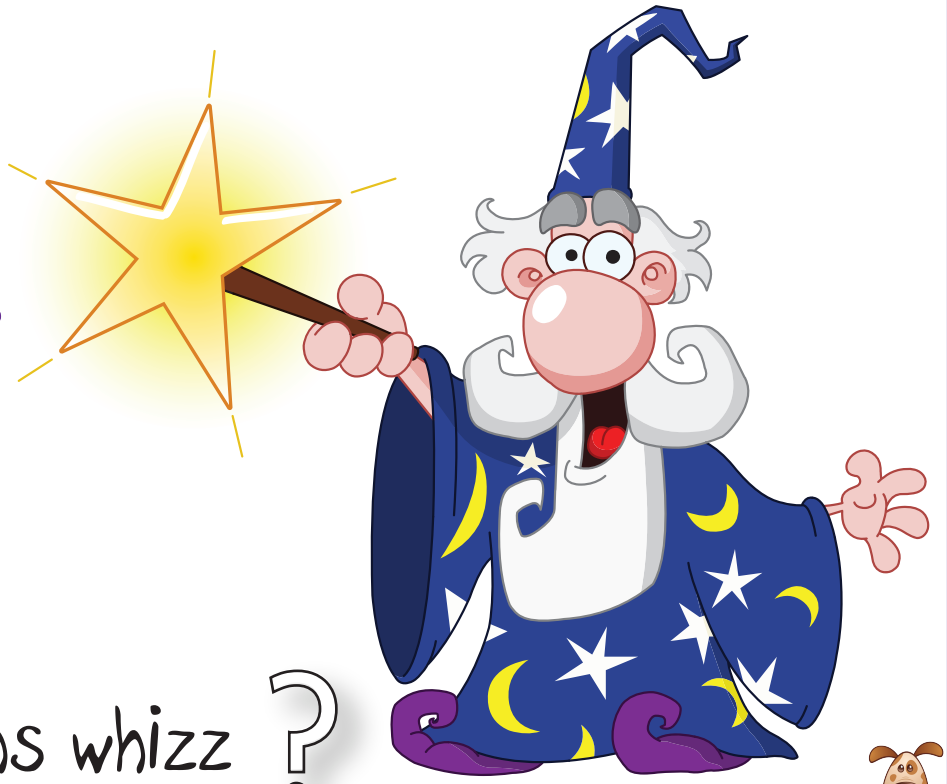

Are you a maths whizz ?

Copyright 2011 www.tpet.co.uk

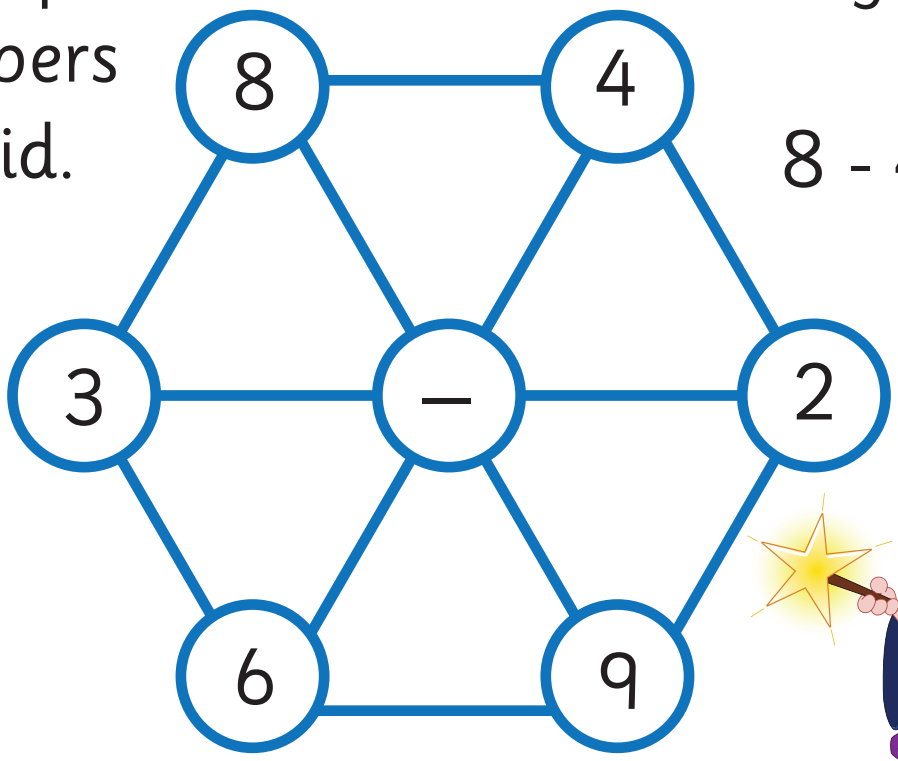

★ Make up subtraction sentences by using the numbers in the grid.

Remember to always start with the larger number.

8 - 4 = 4

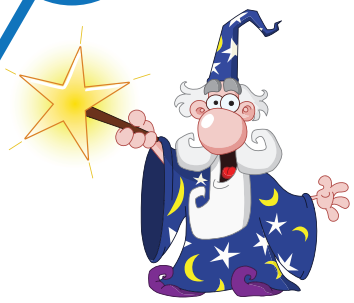

Maths Challenge Cards

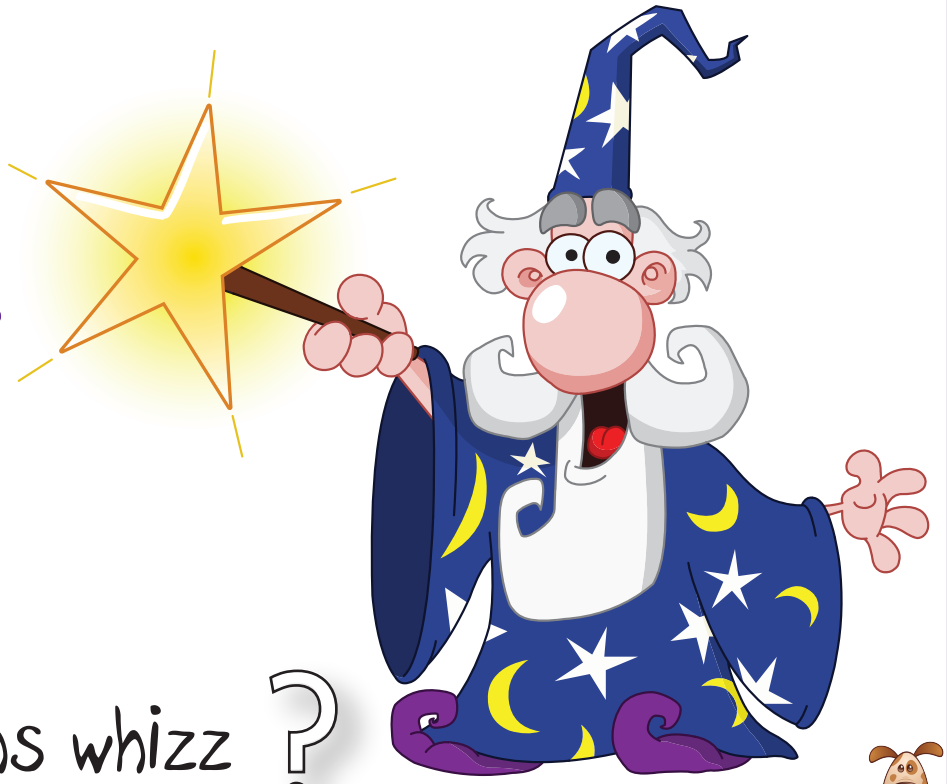

Are you a maths whizz ?

Copyright 2011 www.tpet.co.uk

★ How many different ways can you add 2 of the digit cards below to make 7?

0	1	2	3	4
5	6	7		

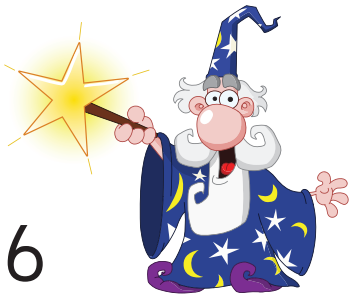

★ I made 7 like this: 1 and 6

Maths Challenge Cards

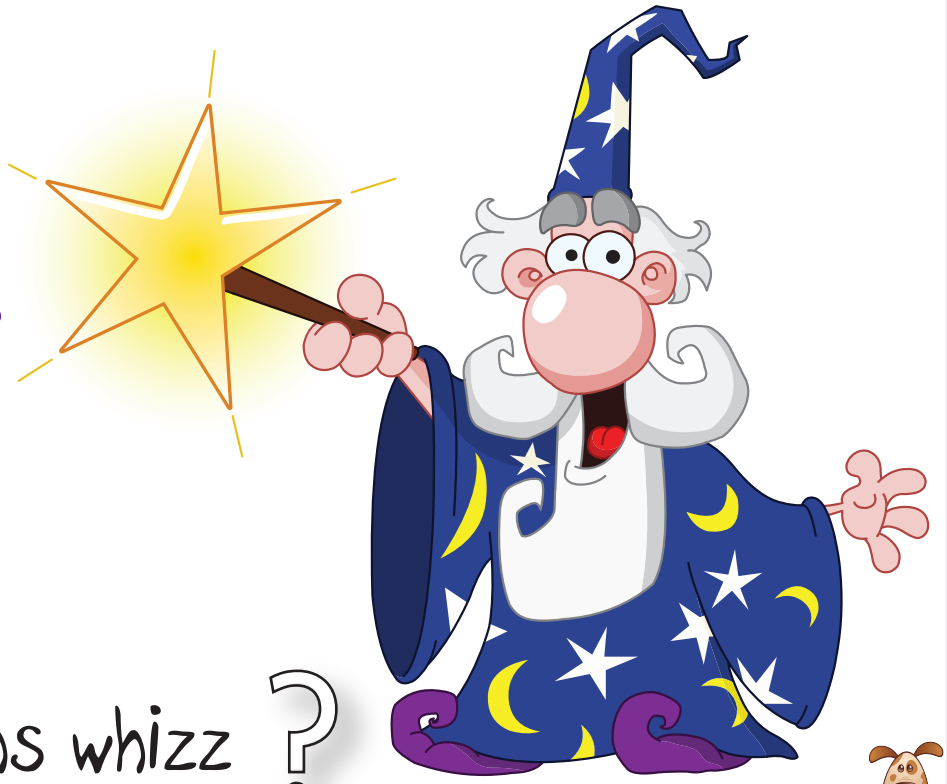

Are you a maths whizz ?

Copyright 2011 www.tpet.co.uk

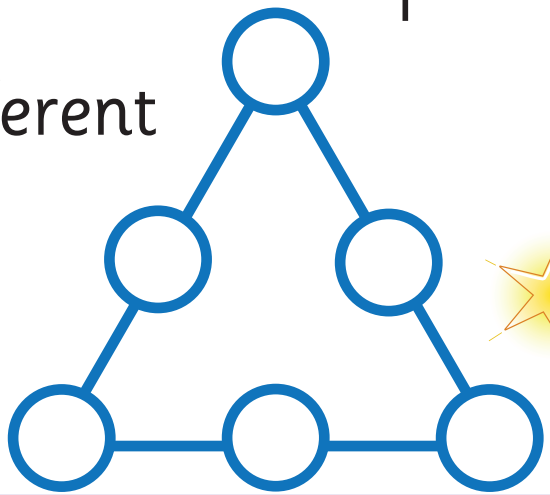

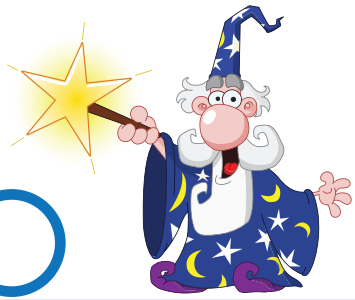

★ Can you put the numbers 2, 3 or 4 in the circles so that each side of the triangle adds up to 9?

★ You can use each number up to 3 times.

★ How many different ways can you find to do it?