Counting Irregular Arrangements to 5

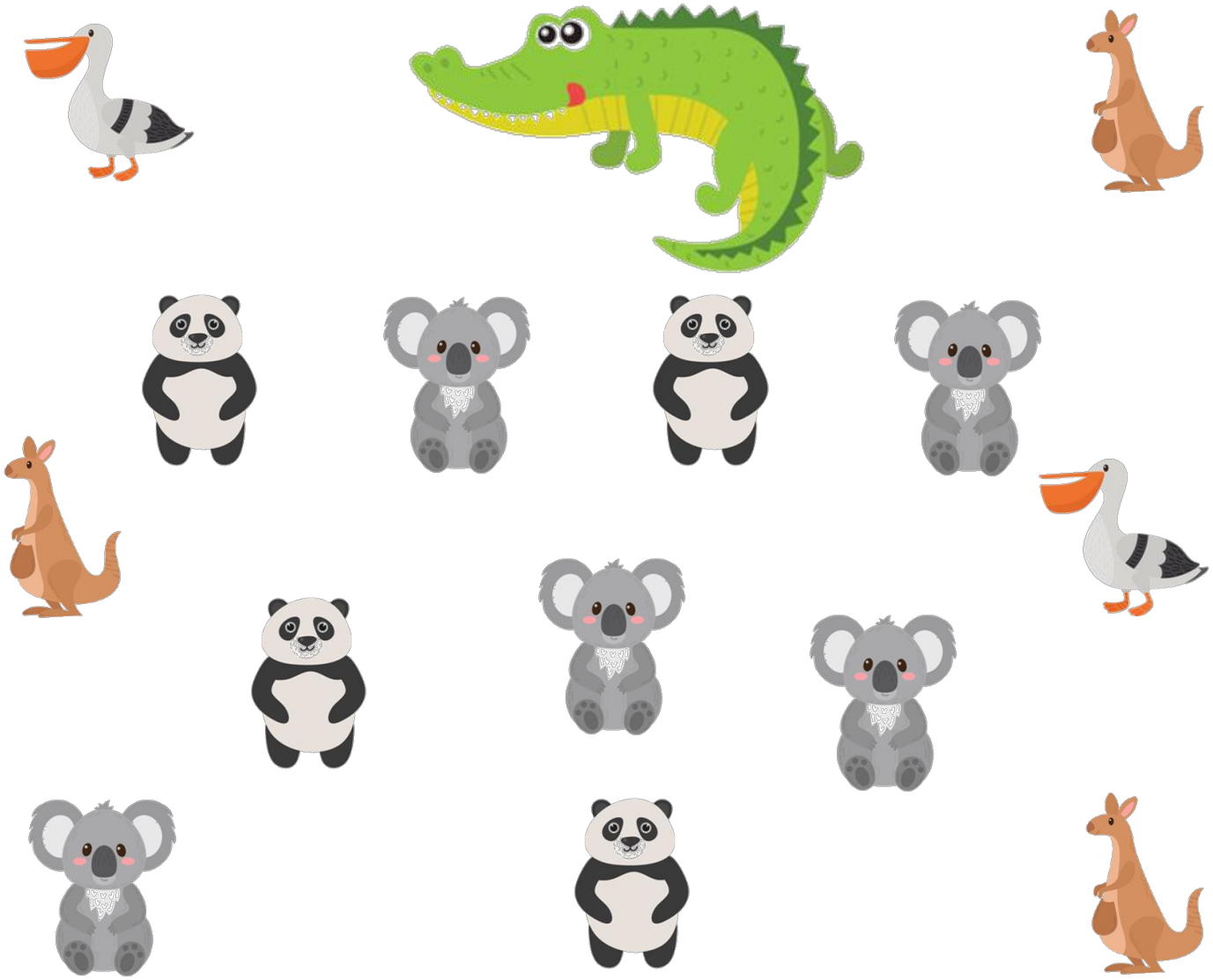

Object	How many?
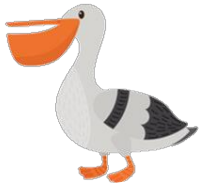	
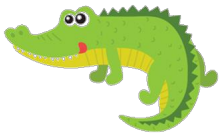	
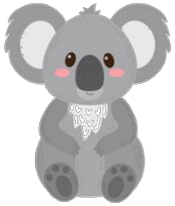	
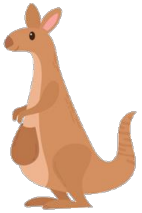	
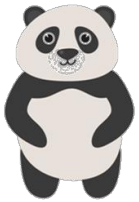	

classroomsecrets.co.uk

© Classroom Secrets Limited 2019

Counting Irregular Arrangements to 5

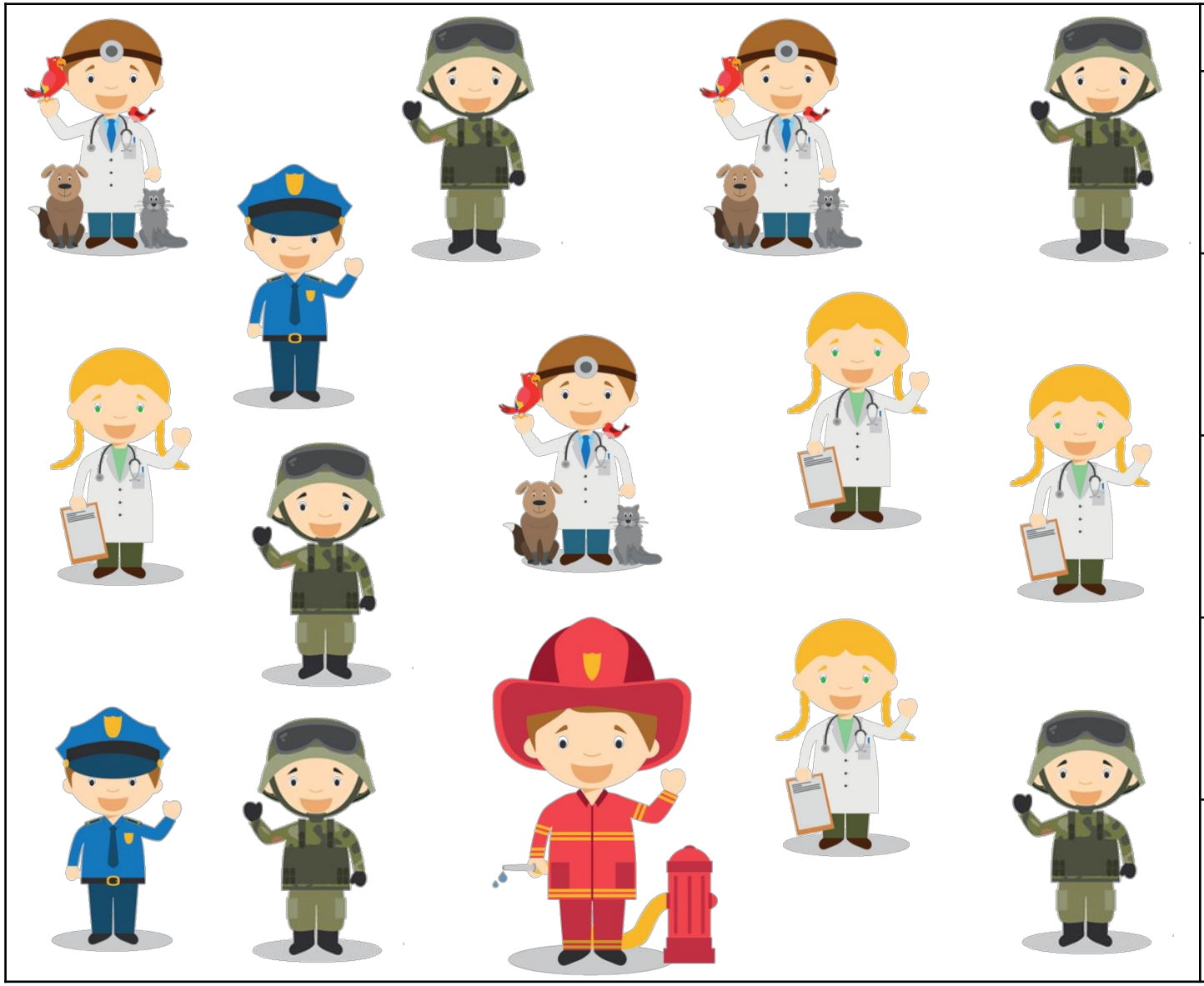

Object	How many?
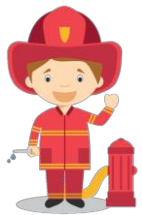	
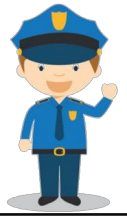	
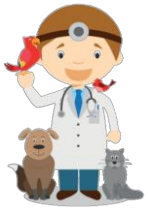	
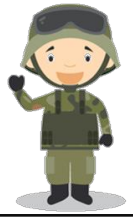	
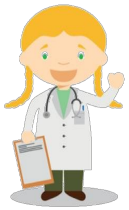	

classroomsecrets.co.uk

© Classroom Secrets Limited 2019